Map Symbols Worksheet

	Symbol	Name
1	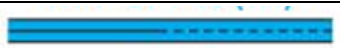	
2	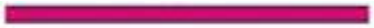	
3	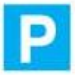	
4	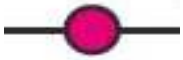	
5	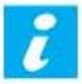	
6	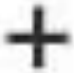	
7	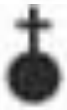	
8	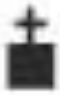	
9	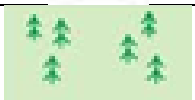	
10		
11	Sch	
12	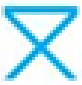	
13	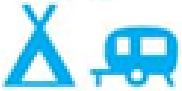	
14	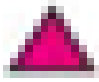	
15	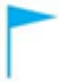	

Which symbol do you think is best? Why?

.....

.....

.....

Which symbol would you improve? Why?

.....

.....

.....

Design a symbol for a:

Rugby Stadium

Library

Cinema

Play Park