Telling the Time

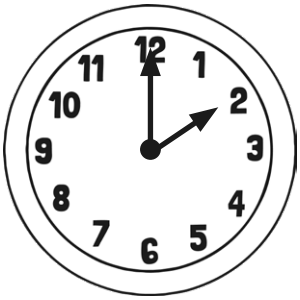

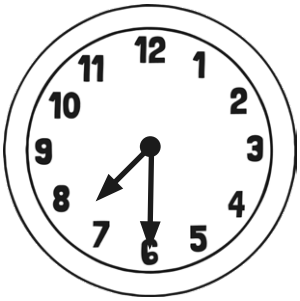

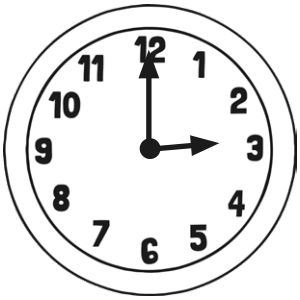

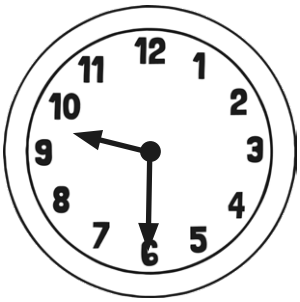

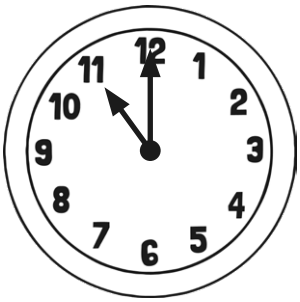

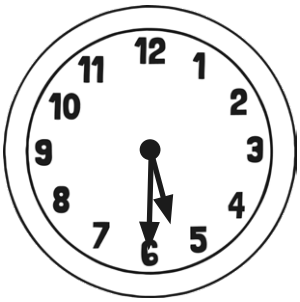

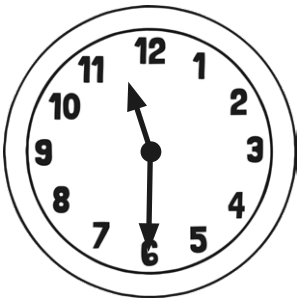

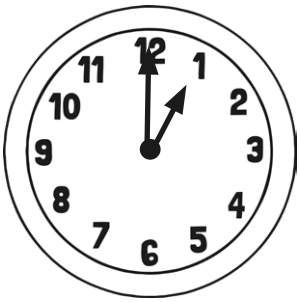

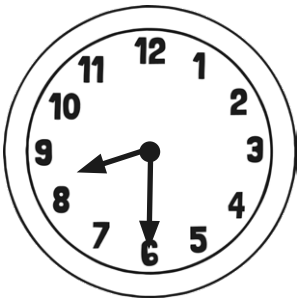

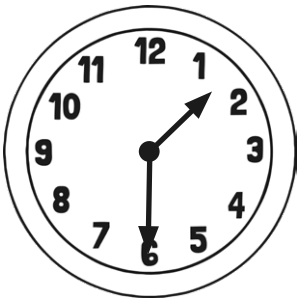

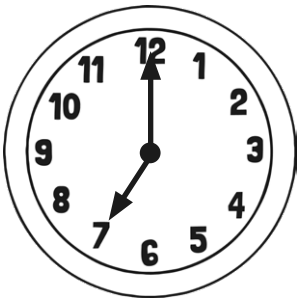

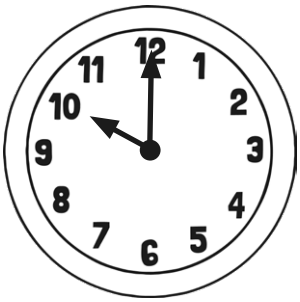

Write down the time each clock is showing on the line underneath.

twinkl Quality Standard Approved
PROUDLY TEACHER CREATED
Subtract the stress, multiply the fun — try our Maths App!
twinkl.co.uk/apps/maths
MATHS APP

Telling the Time **Answers**

Write down the time each clock is showing on the line underneath.

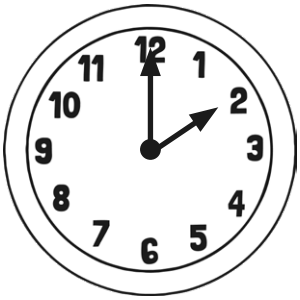

2 o'clock / 2:00

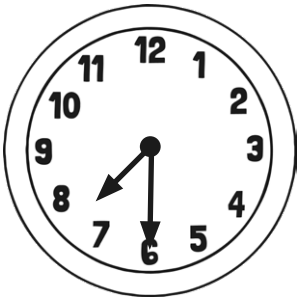

Half past 7 / 7:30

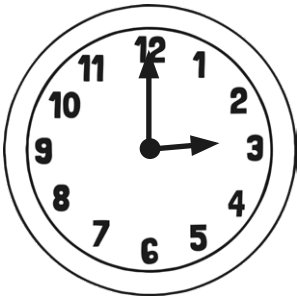

3 o'clock / 3:00

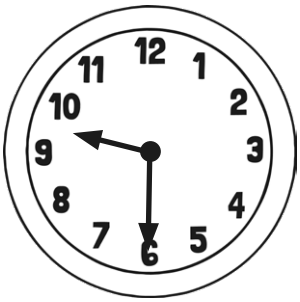

Half past 9 / 9:30

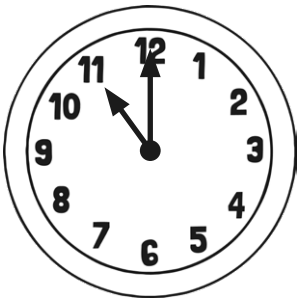

11 o'clock / 11:00

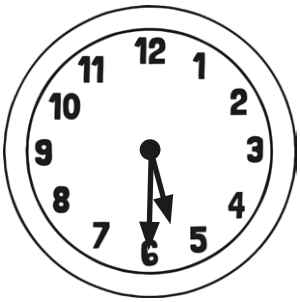

Half past 5 / 5:30

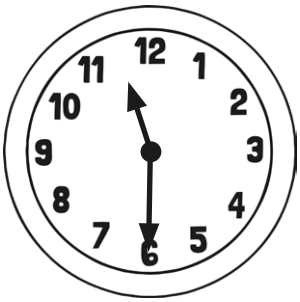

Half past 11 / 11:30

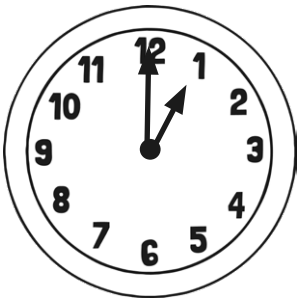

1 o'clock / 1:00

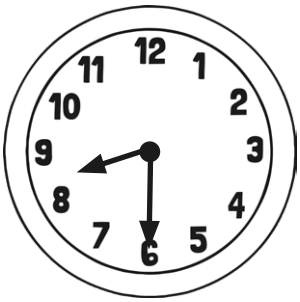

Half past 8 / 8:30

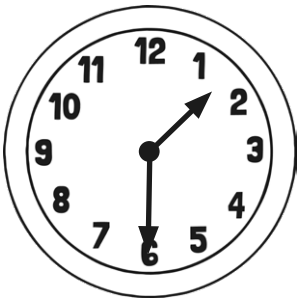

Half past 1 / 1:30

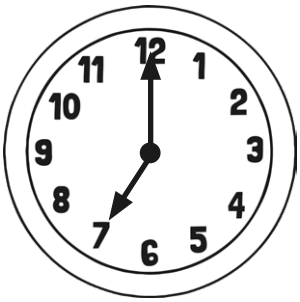

7 o'clock / 7:00

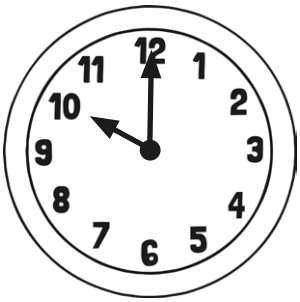

10 o'clock / 10:00

twinkl Quality Standard Approved

PROUDLY TEACHER CREATED

Subtract the stress, multiply the fun — try our Maths App!
twinkl.co.uk/apps/maths

MATHS APP