Fact Family

Use the bar model to help you write each fact family.

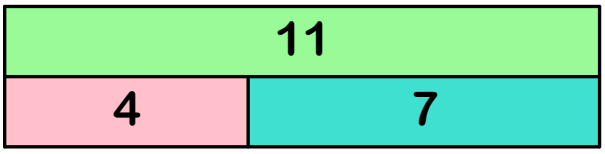

Fact Family

4+7=11	

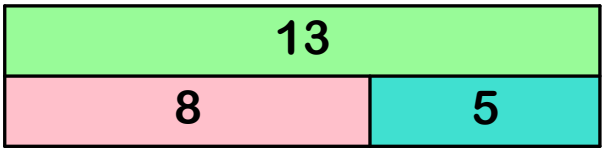

Fact Family

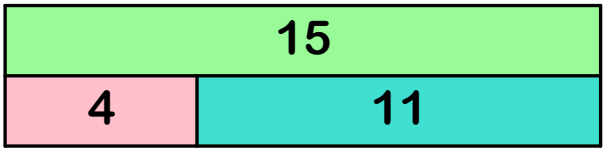

Fact Family

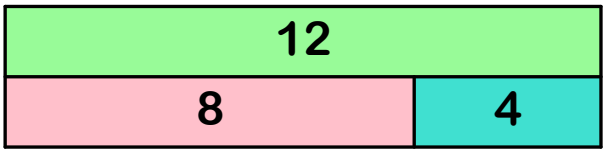

Fact Family

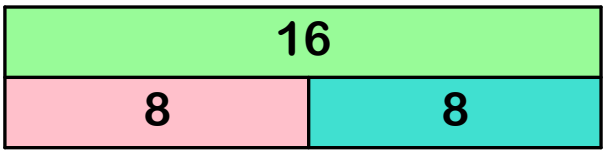

Fact Family

Fact Family

Use the bar model to help you write each fact family.

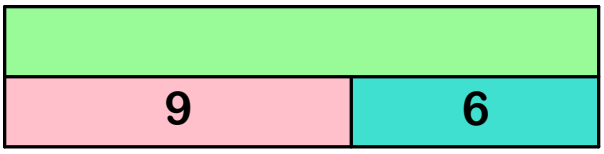

Fact Family

9+6=15	

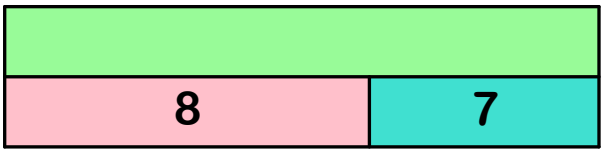

Fact Family

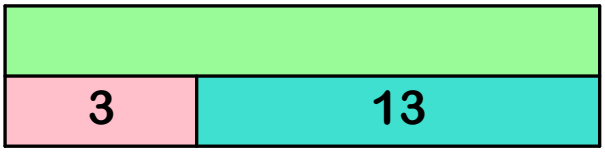

Fact Family

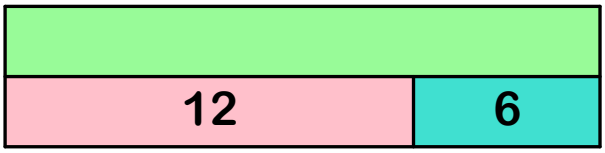

Fact Family

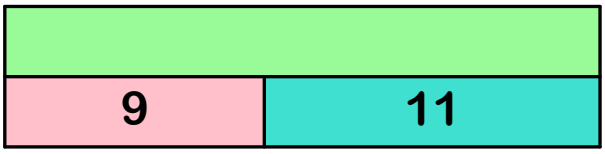

Fact Family
